Explain or write the instructions that you would give to get your Beebot to the different places on the grid.

		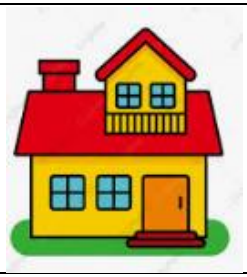				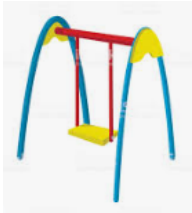
				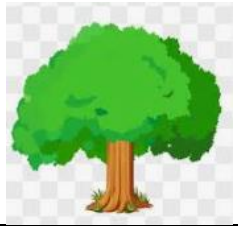		
	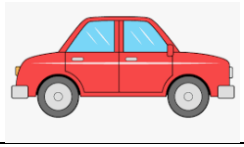					
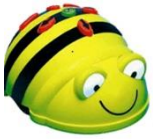						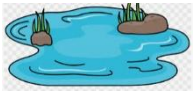

You can move forwards or backwards. How many spaces do you need to move? You can also turn left or right. Make sure you tell your Beebot to do things in the right order.